# Visualizing Equivalent Fractions Worksheet

Name: _____

paste drawing here

Small Gear Number

Reduced Fraction

Large Gear Number

paste drawing here

Small Gear Number

Reduced Fraction

Large Gear Number

# Visualizing Equivalent Fractions Worksheet, cont.

What similarities do you see between the two images? _____

_____

_____

What differences do you see between the two images? _____

_____

_____

How does the ratio between the numerator and denominator affect the pattern?

_____

_____

_____

What do images made with equivalent fractions have in common? _____

_____

_____

_____

_____